You need one set of tangram pieces.

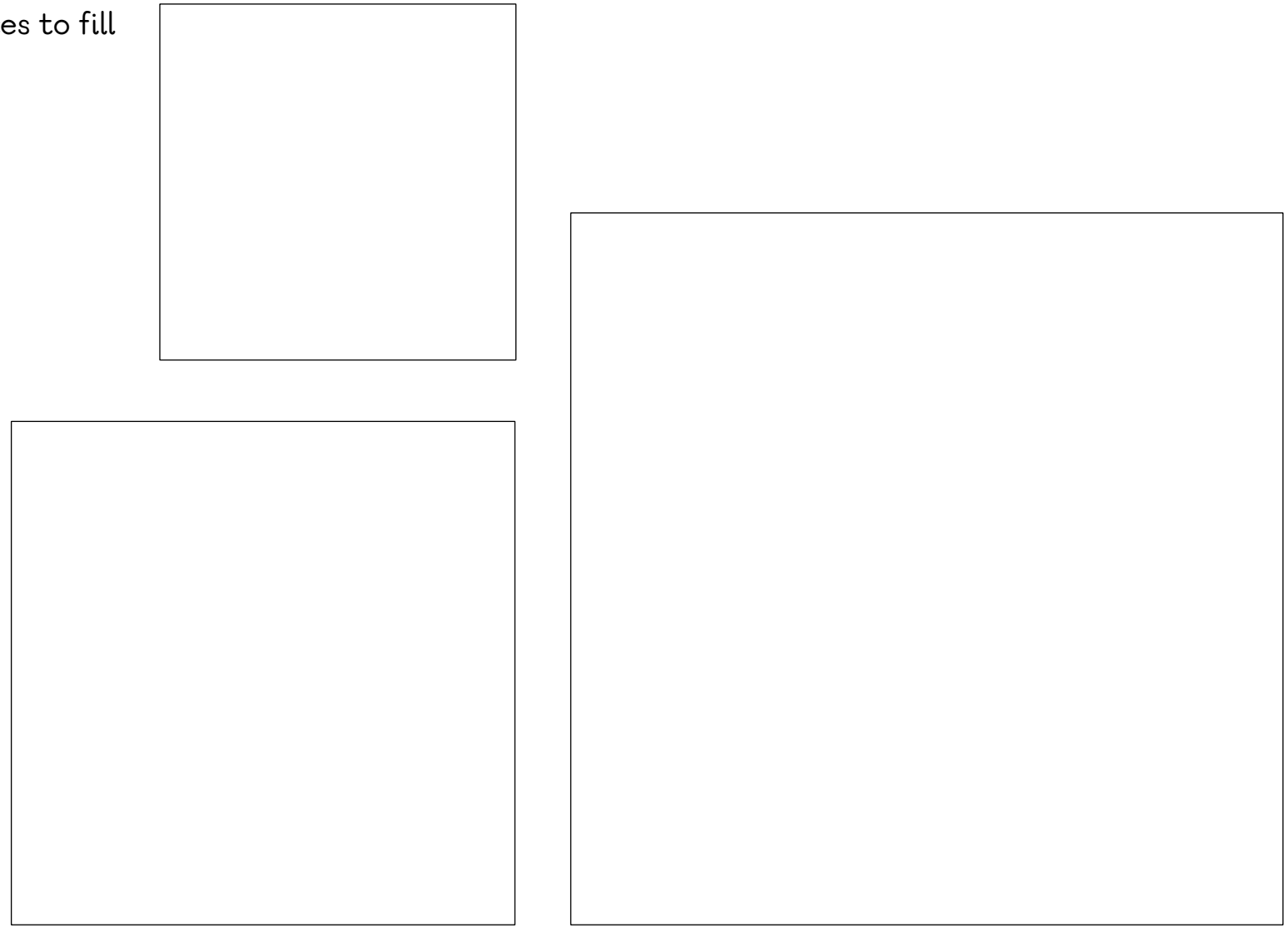

❍ Use some of the pieces to fill all 3 squares.

© Bob Ansell

You need one set of tangram pieces.

- This triangle costs £1.

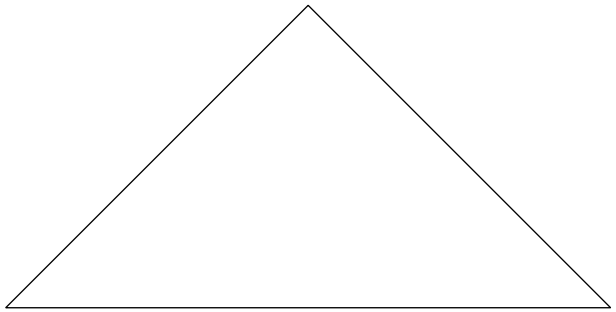

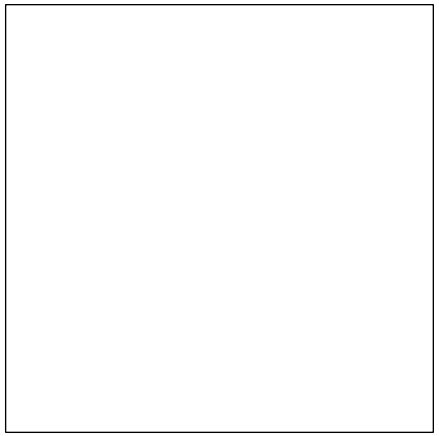

- Find the cost of each of these squares.

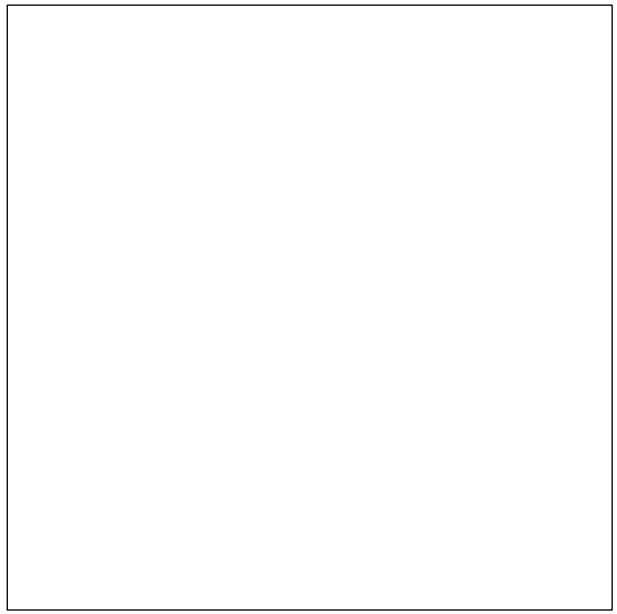

- Use all of the tangram pieces to make 2 symmetrical shapes which cost £8 each.

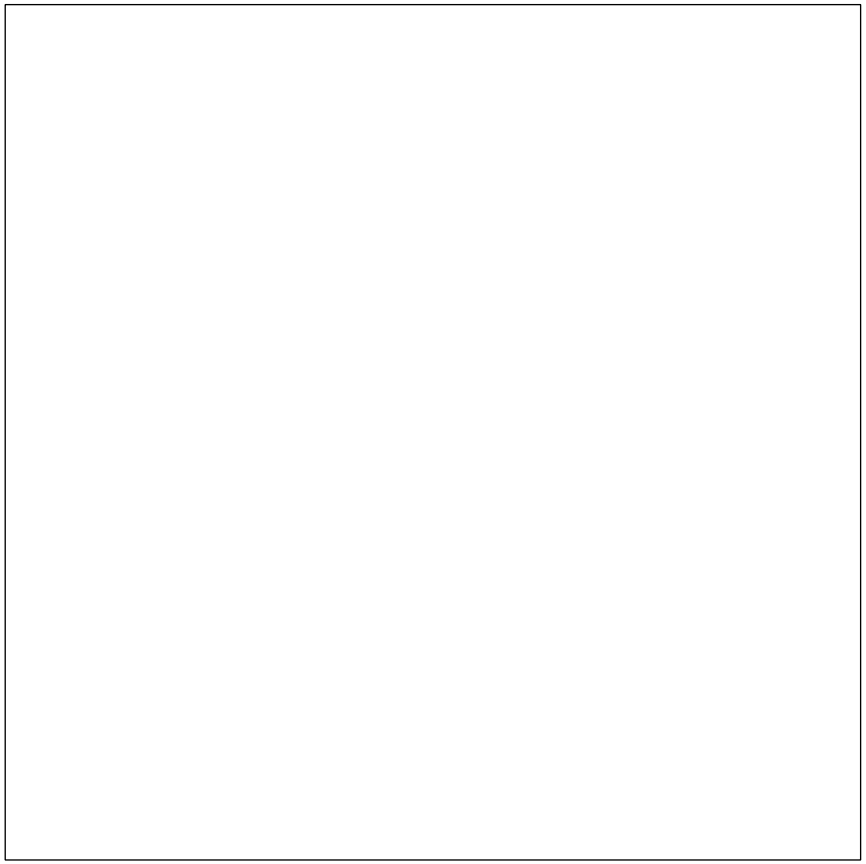

© Bob Ansell

Tangram Pieces

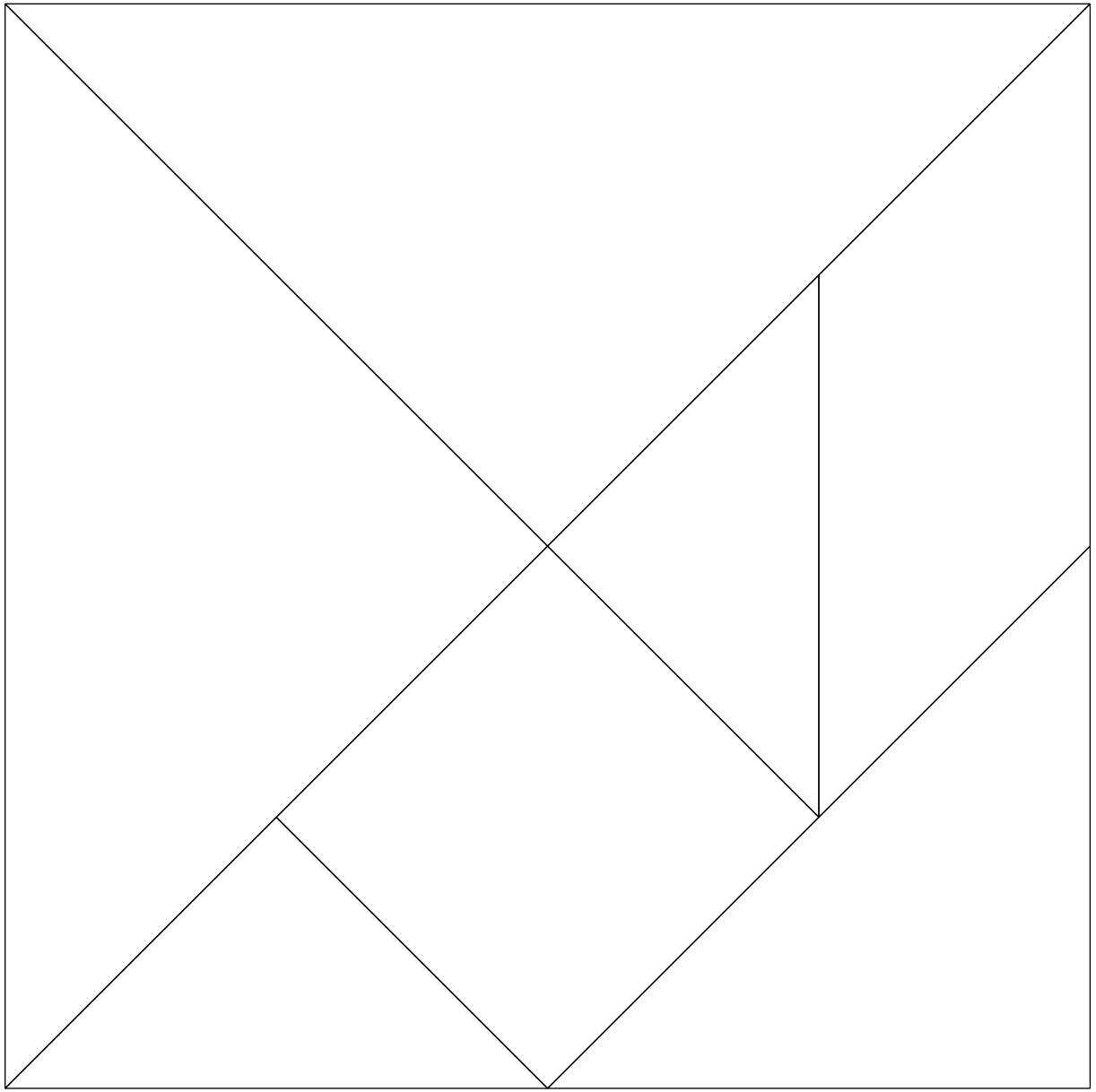

You can use this tangram for the puzzles.

© Bob Ansell